Number line to 100

Key learning

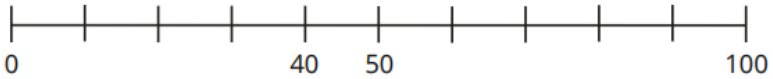

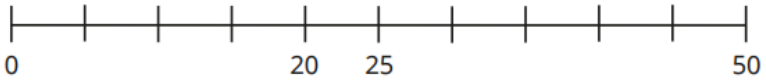

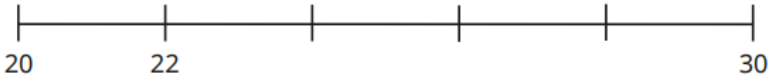

- Complete the number lines.

- What numbers are the arrows pointing to?

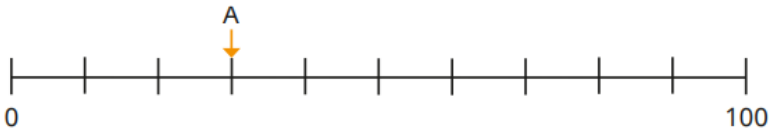

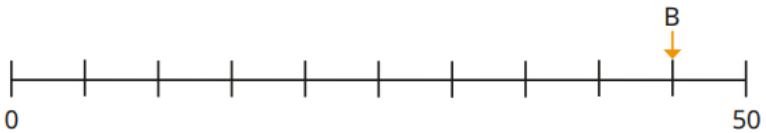

- Draw an arrow to show where each number belongs on the number line.

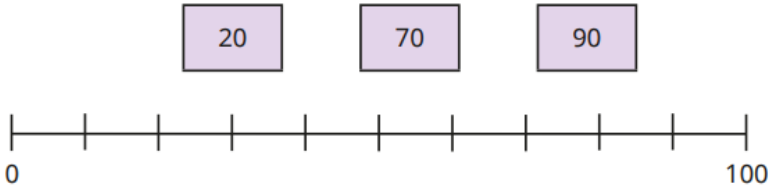

- Draw an arrow to estimate where each number belongs on the number line.

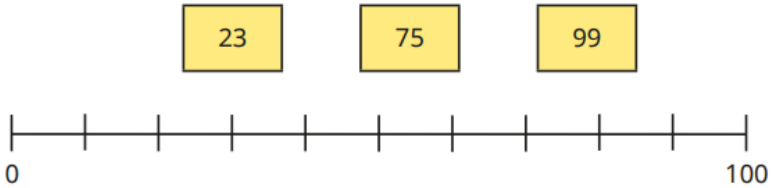

Why can you only estimate where each number belongs?

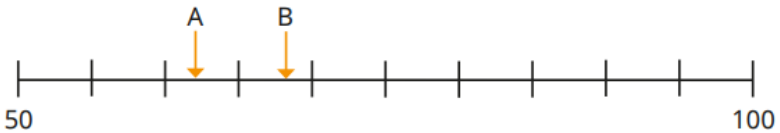

- Estimate the numbers the arrows are pointing to.